Name: _____

Fill in the numbers to complete the song lyrics.

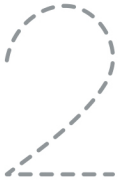

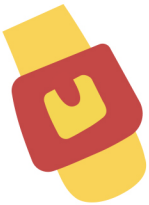

my

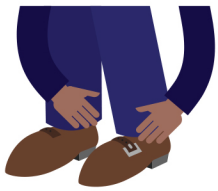

_____ _____

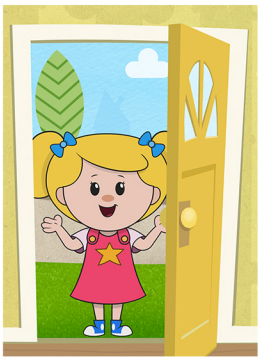

the

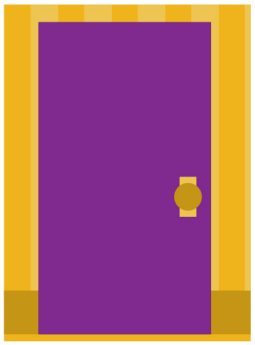

_____ _____

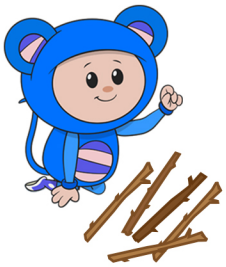

up

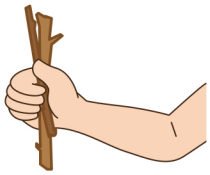

_____ _____

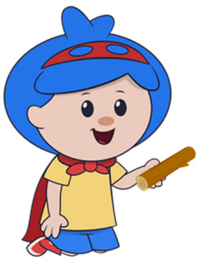

them

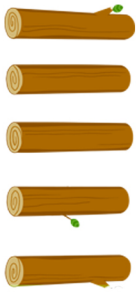

_____ _____

do it again!

_____ _____

Watch and sing along to “One, Two, Buckle My Shoe” on YouTube.
Visit our website for more free resources at www.mothergooseclub.com

MOTHER GOOSE CLUB®

Name: _____

Circle which side has more items.

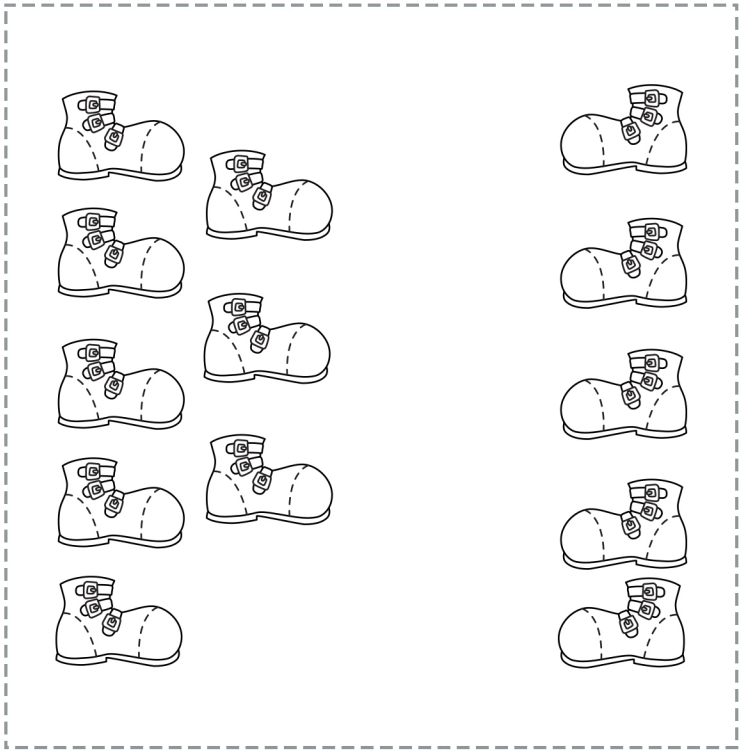

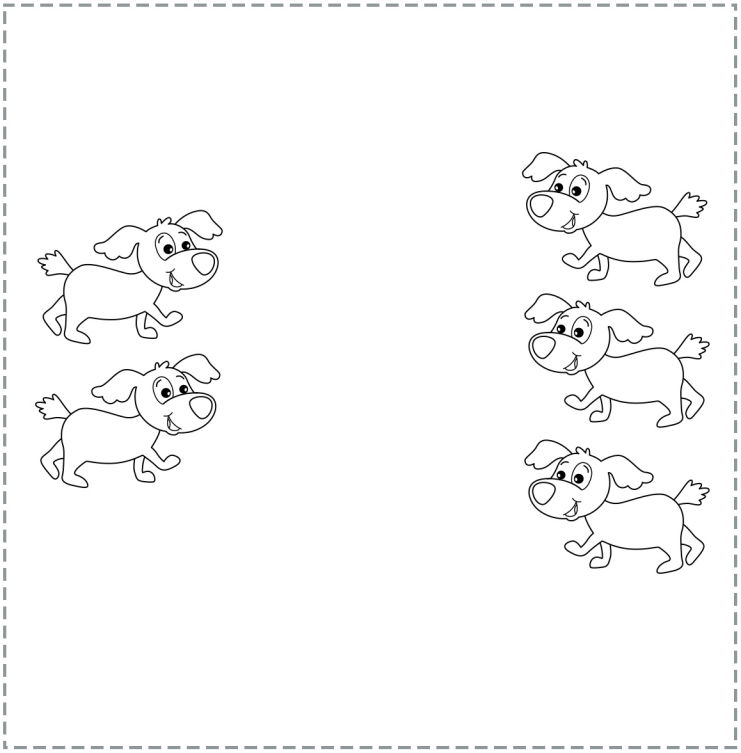

Circle which side has less items.

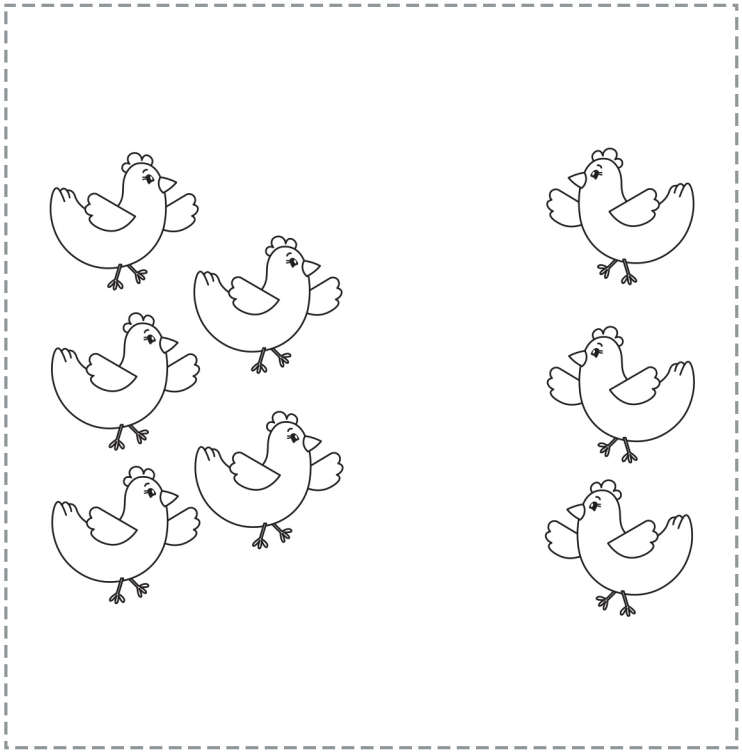

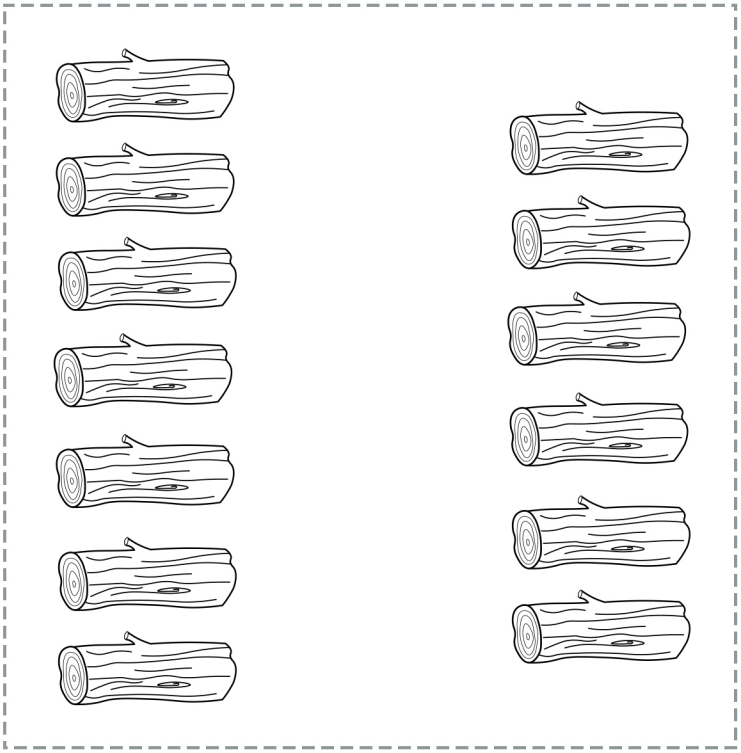

Watch and sing along to “One, Two, Buckle My Shoe” on YouTube.
Visit our website for more free resources at www.mothergooseclub.com

MOTHER GOOSE CLUB®