Name: _____

Count the items in each box
Then circle the number of items.

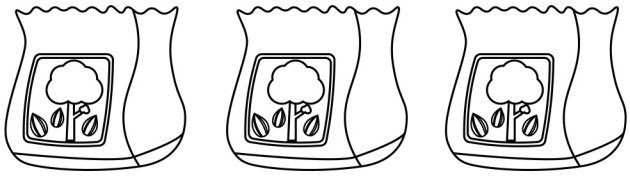

Count the bags.

8 3 1

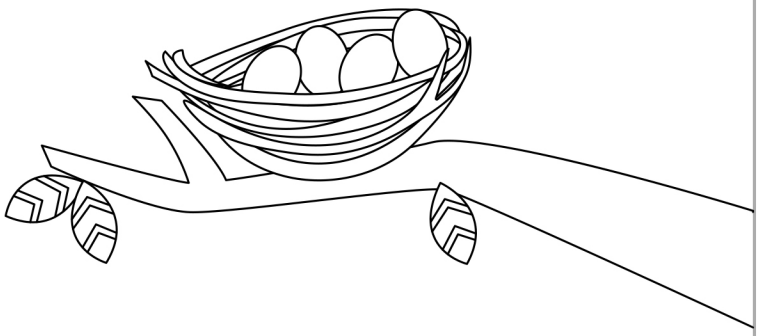

Count the eggs.

4 7 2

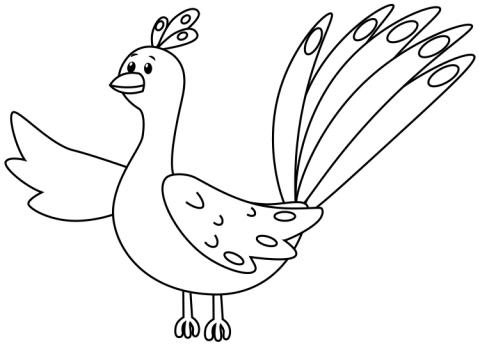

Count the tails.

9 6 5

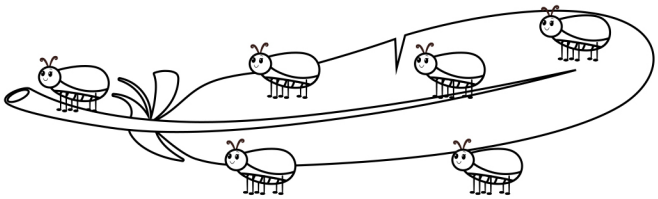

Count the fleas.

3 6 7

Watch and sing along to “The Green Grass Grew All Around” on YouTube.
Visit our website for more free resources at www.mothergooseclub.com

MOTHER GOOSE CLUB®

Name: _____

Watch “The Green Grass Grew All Around”.
Then put the pictures in the order they happen in the video.

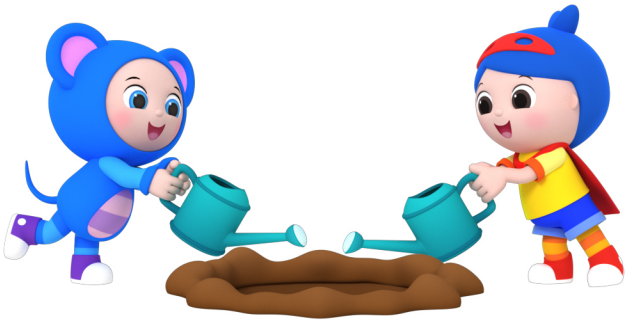

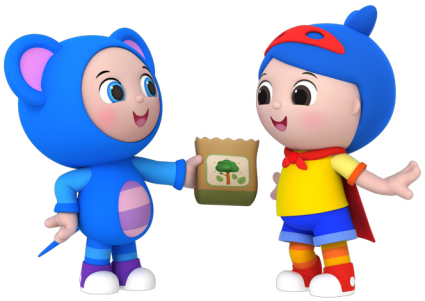

1

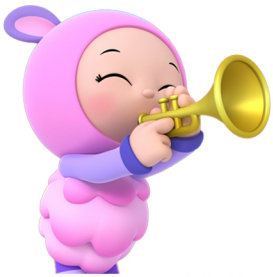

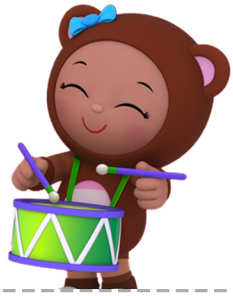

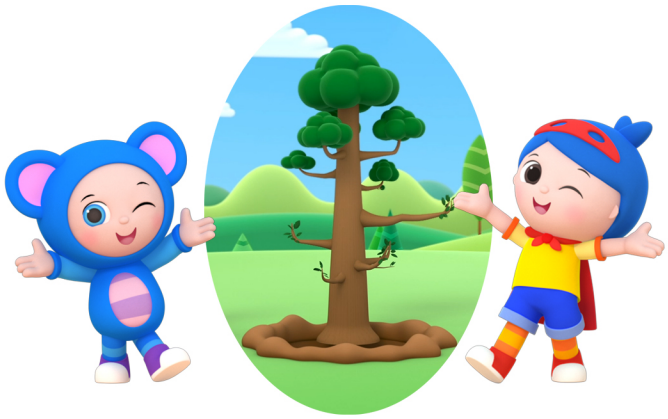

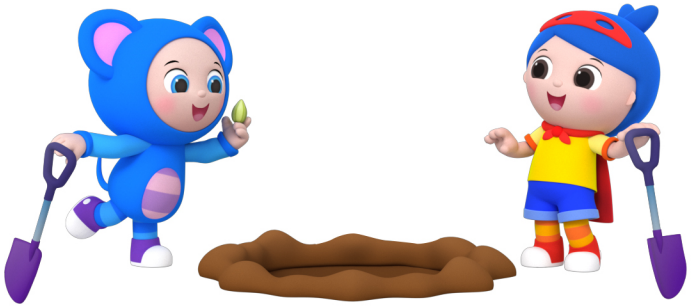

Watch and sing along to “The Green Grass Grew All Around” on YouTube.
Visit our website for more free resources at www.mothergooseclub.com

MOTHER GOOSE CLUB®