Name: _____

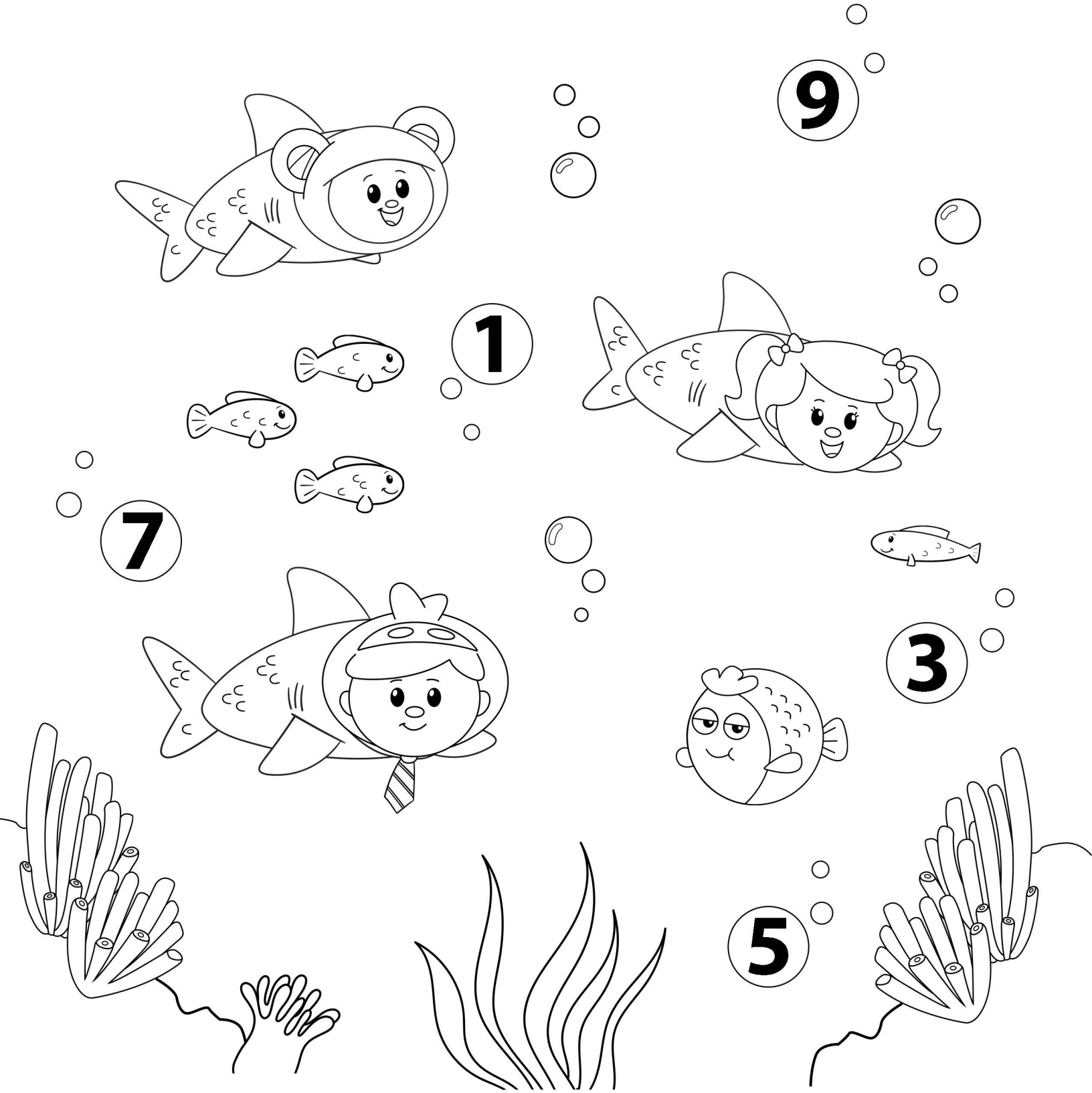

Count all of the members of Baby Shark's family.
Then circle the bubble with the correct number.

Watch and sing along to “Baby Shark” on YouTube.
Visit our Website for more Free Resources at www.mothergooseclub.com

MOTHER GOOSE CLUB®